Prénom : _____ Date : _____

Quantités et nombres : Savoir dénombrer jusqu'à la quantité 4

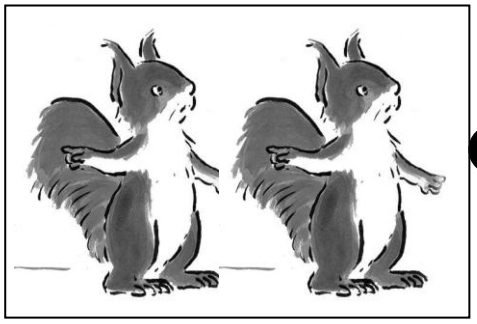

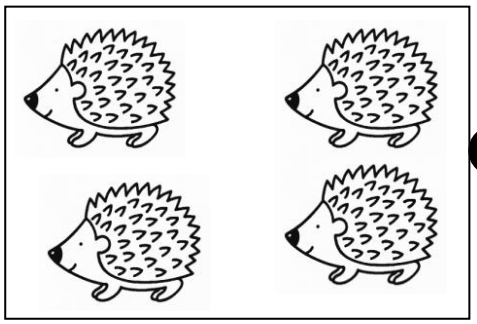

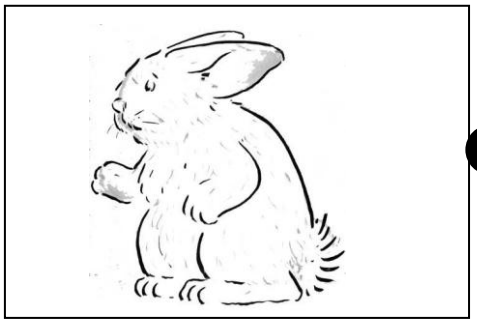

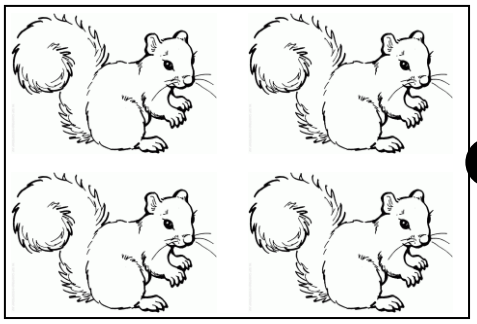

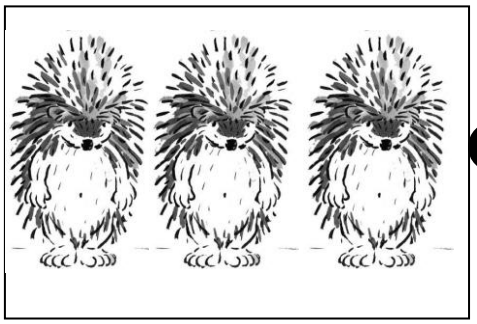

Consigne : Compte le nombre d'objets de chaque case et relie les au bon chiffre.

1

2

3

4

☺ 😐 ☹